MAT221

Worksheet 2

1. Circle the object which can hold less quantity.

a. 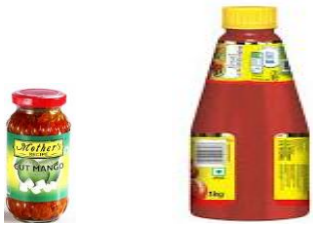	**b.** 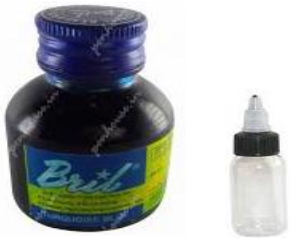
c. 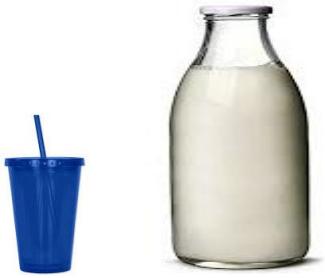	**d.** 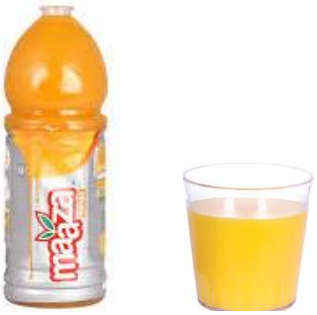

II. Choose the Most Suitable units of capacity litre or Millilitre

a. a bottle of hair oil----------	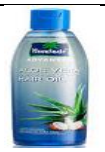
b. a glass of juice ----------	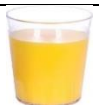
c. a bottle of cough syrup----------	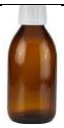
d. a diesel can ----------	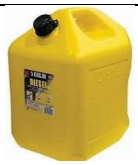
d. a bottle of milk ----------	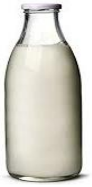
e. a bucket of water ----------	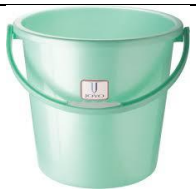